Planet Puzzles

Read the questions and circle the right answers.

1.

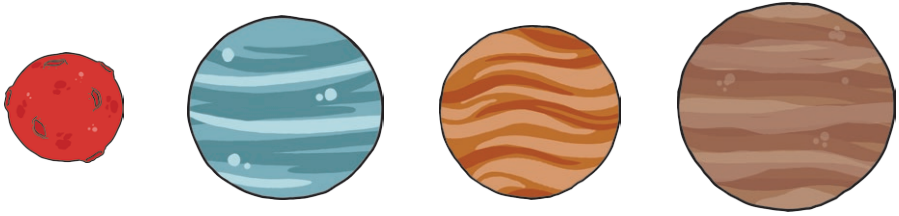

Circle the smallest planet.

2.

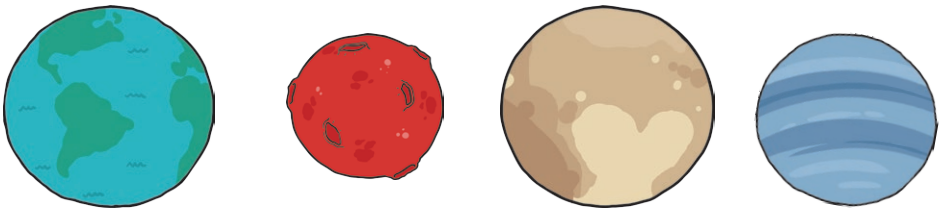

Circle the planet with stripes.

3.

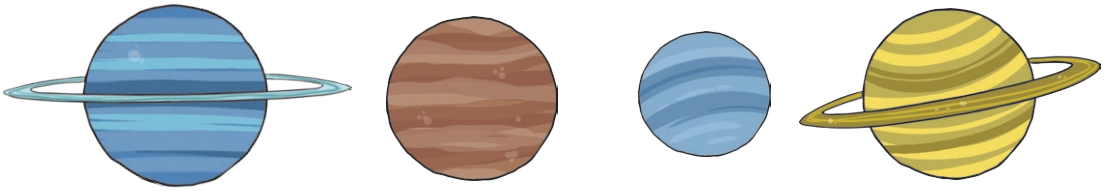

Circle the blue planets.

4.

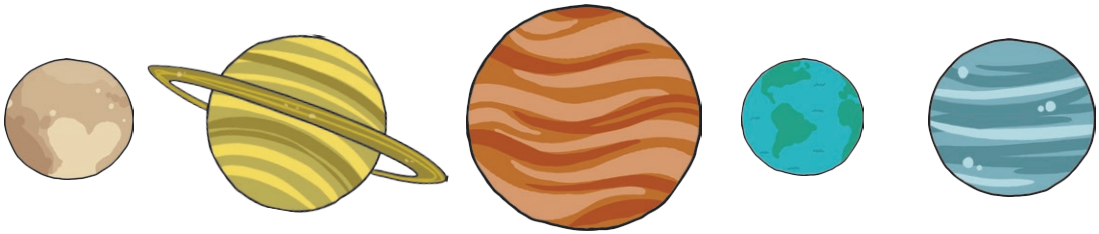

Circle the biggest planet.

5.

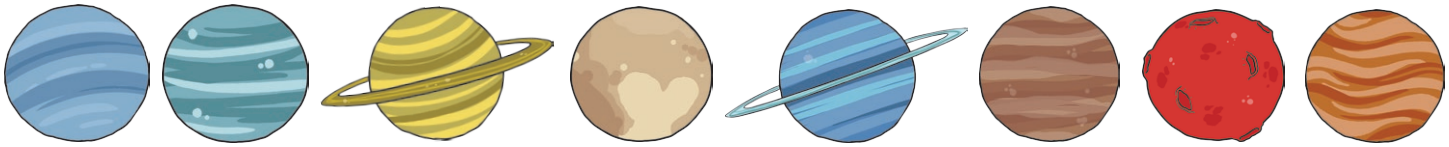

Circle the planets with rings.

6.

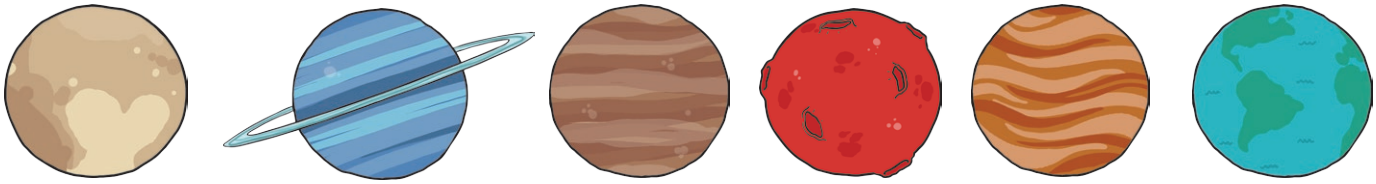

Circle half of the planets.

Planet Puzzles

Read the questions and circle the right answers.

1.

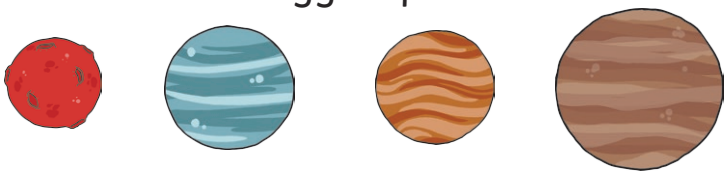

Circle the biggest planet.

2.

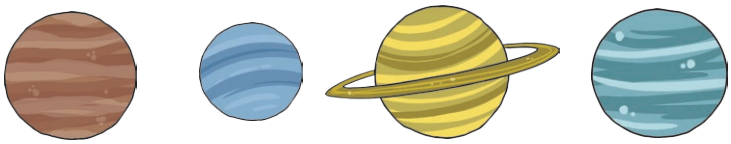

Circle the planet with rings.

3.

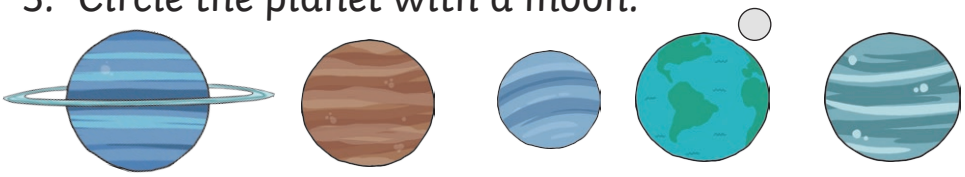

Circle the planet with a moon.

4.

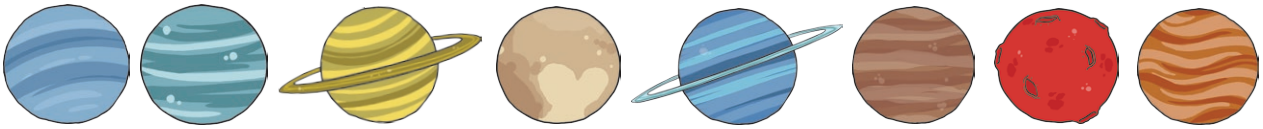

Circle a quarter of planets.

5.

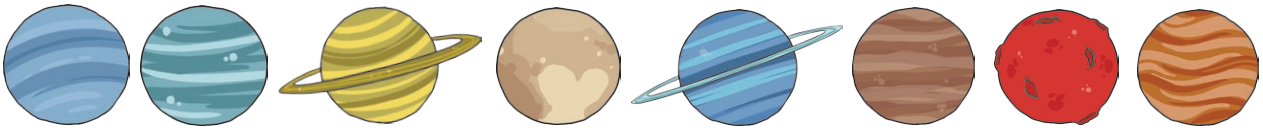

Circle the third planet from the left.

6.

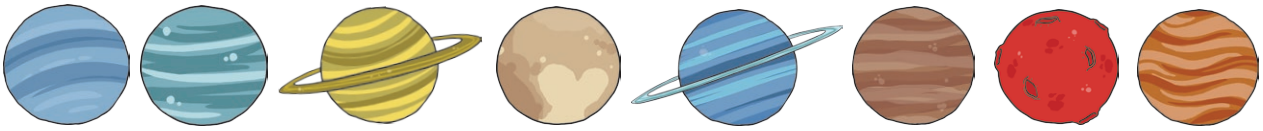

Circle the second planet from the right.

7.

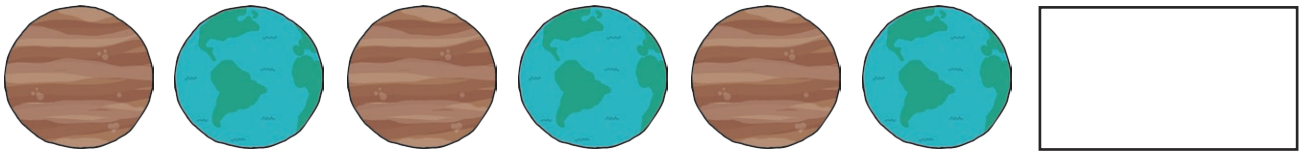

What planet comes next in this sequence? Draw the right planet.

8.

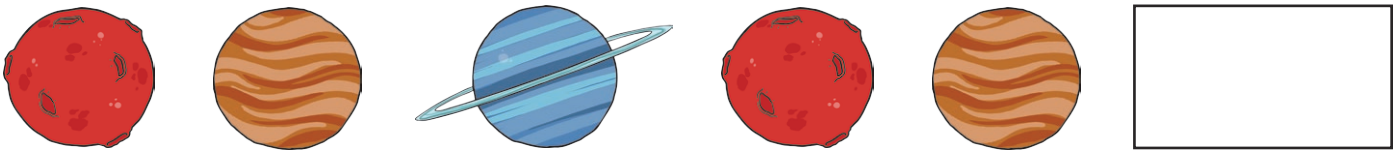

What planet comes next in this sequence? Draw the right planet.

Planet Puzzles

Read the questions and circle the right answers.

1.

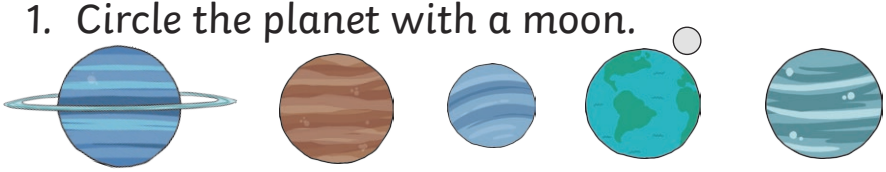

Circle the planet with a moon.

2.

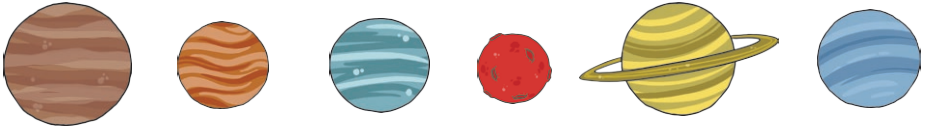

Circle the smallest planet.

3.

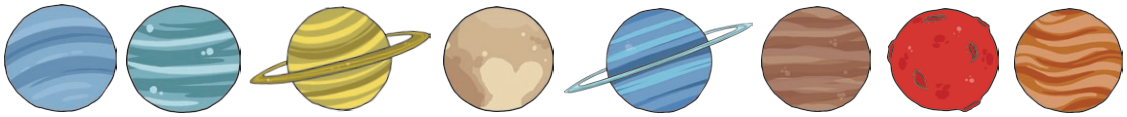

Circle the fourth planet from the right.

4.

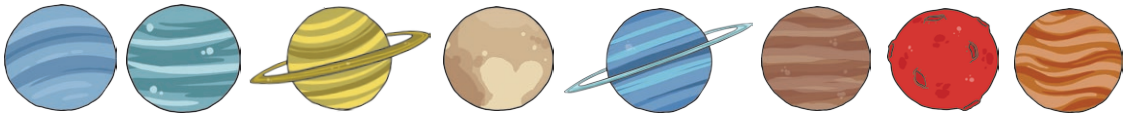

Circle the third planet from the left.

5.

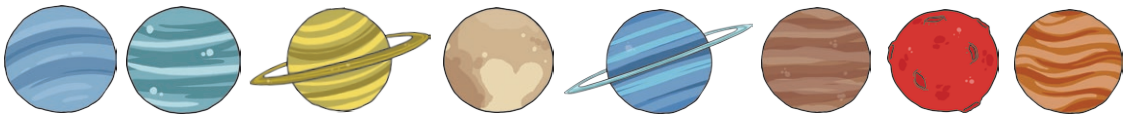

Circle the fifth planet from the left.

6.

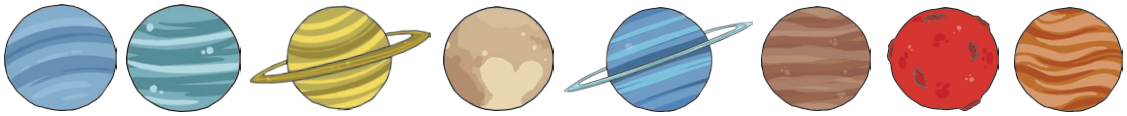

Circle the sixth planet from the right.

7.

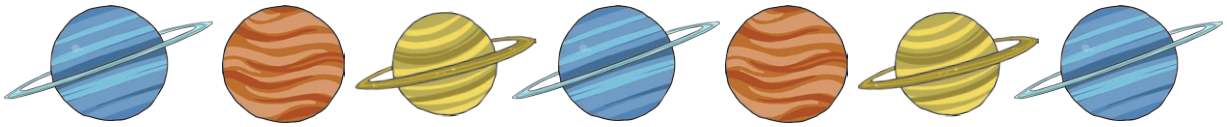

What planet comes next in this sequence? Draw the planet that is missing.

8.

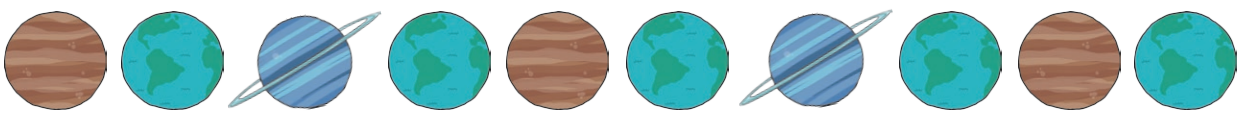

What planet comes next in this sequence? Draw the planet that is missing.

9.

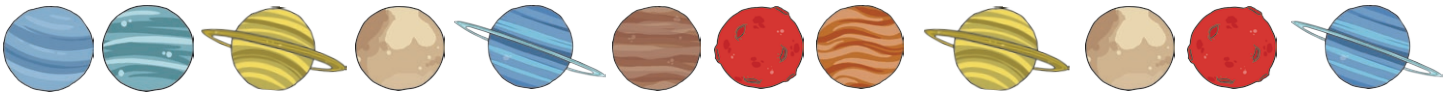

Circle half of the planets.

10. Create your own problem using the planets.

Planet Puzzles - Answers

Read the questions and circle the right answers.

1.

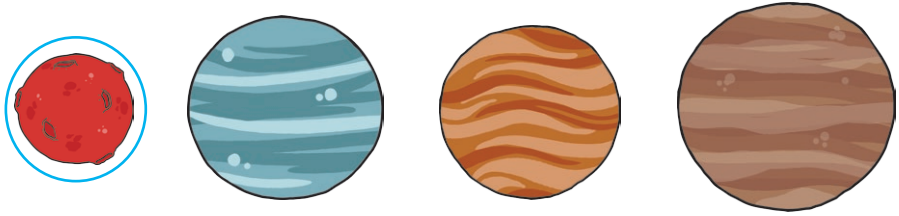

Circle the smallest planet.

2.

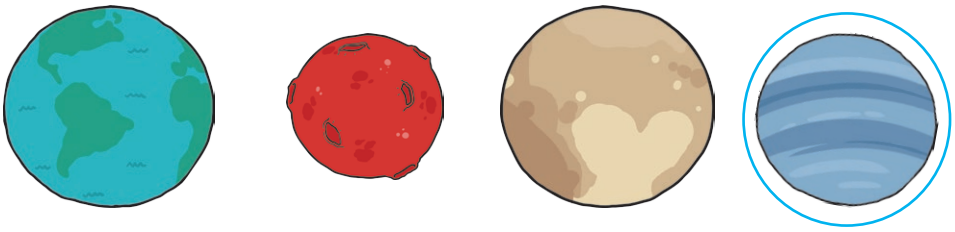

Circle the planet with stripes.

3.

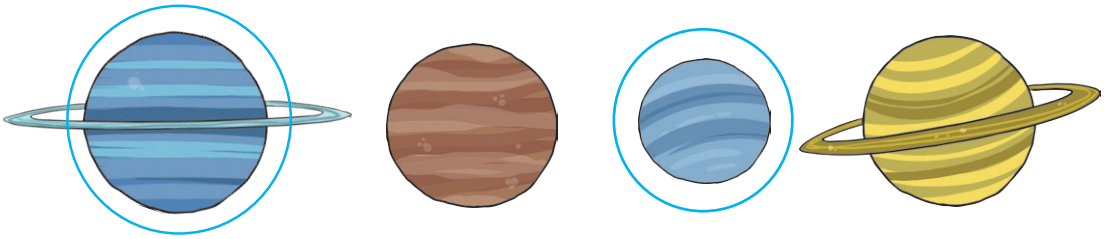

Circle the blue planets.

4.

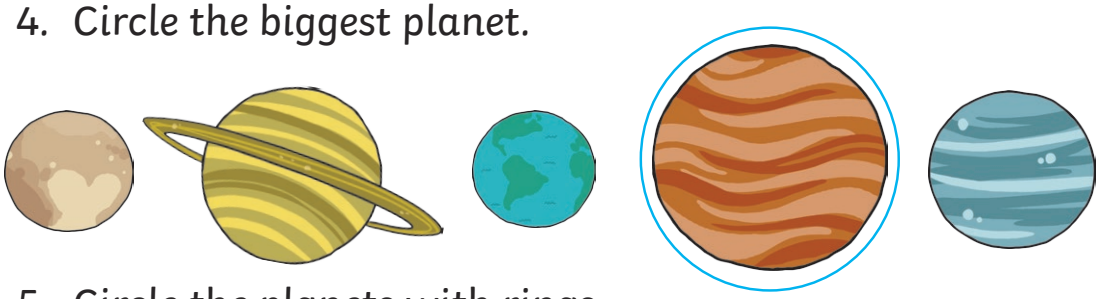

Circle the biggest planet.

5.

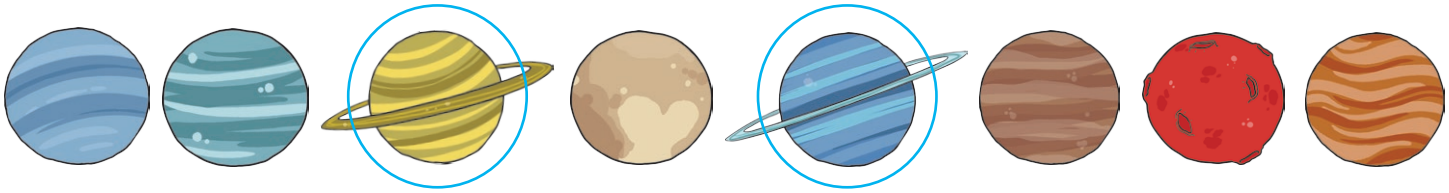

Circle the planets with rings.

6.

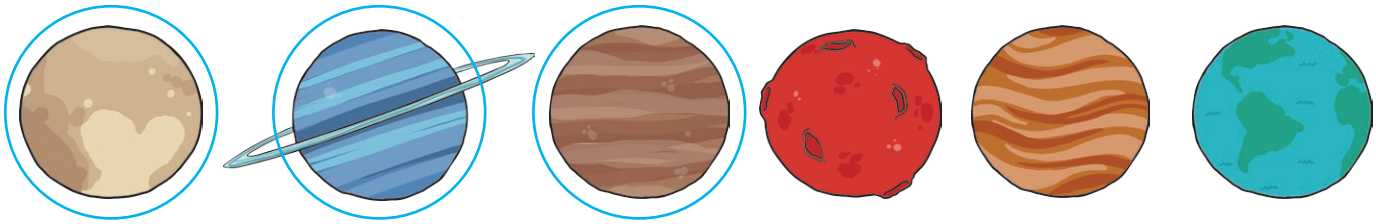

Circle half of the planets. (Accept any three planets)

Planet Puzzles - Answers

Read the questions and circle the right answers.

1.

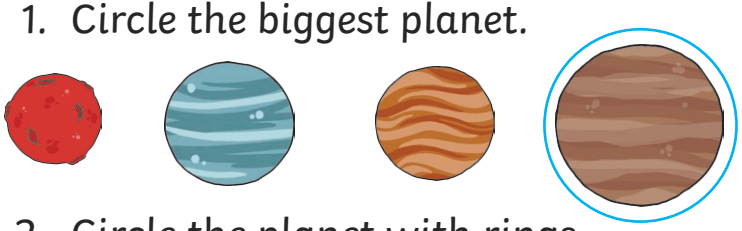

Circle the biggest planet.

2.

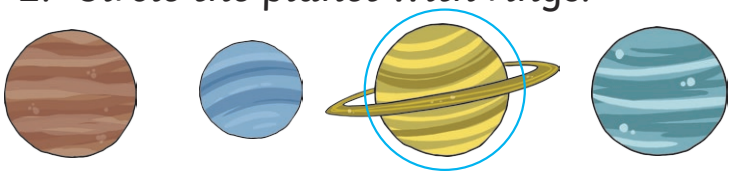

Circle the planet with rings.

3.

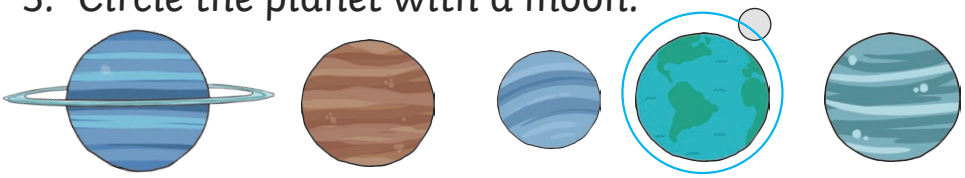

Circle the planet with a moon.

4.

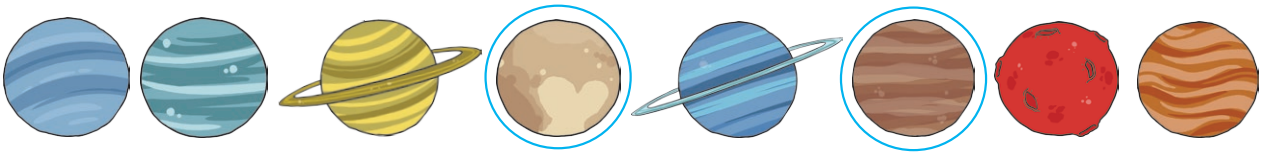

Circle a quarter of planets. (Accept any two planets.)

5.

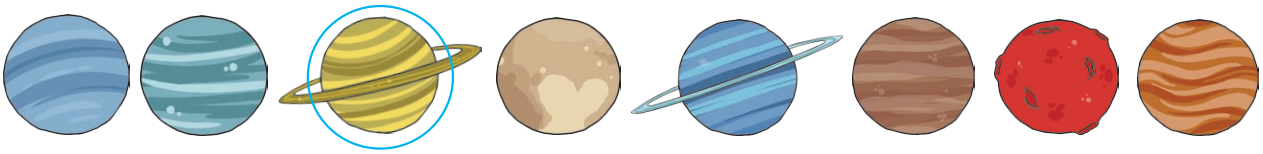

Circle the third planet from the left.

6.

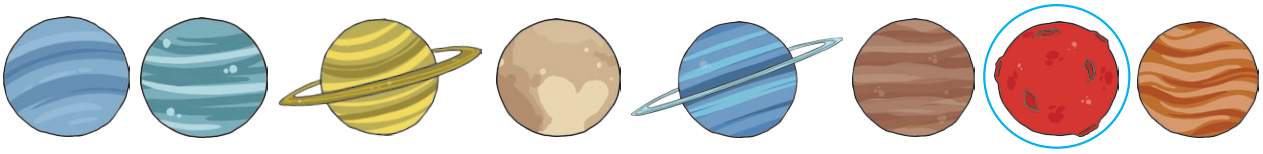

Circle the second planet from the right.

7.

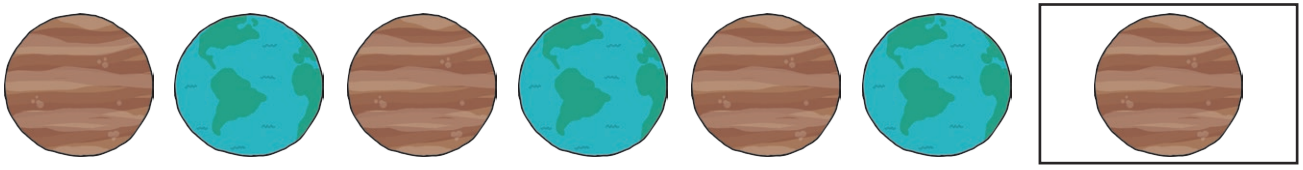

What planet comes next in this sequence? Draw the right planet.

8.

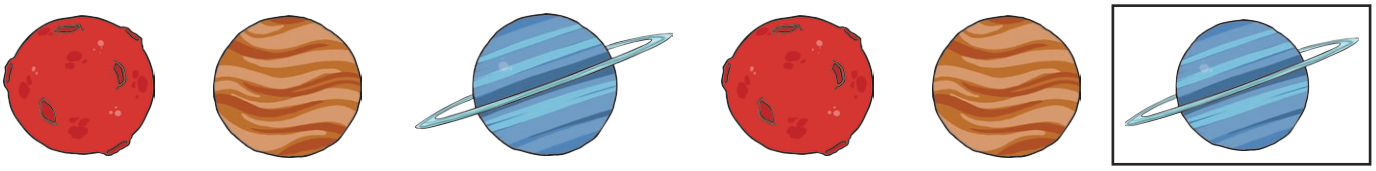

What planet comes next in this sequence? Draw the right planet.

Planet Puzzles - Answers

Read the questions and circle the right answers.

1.

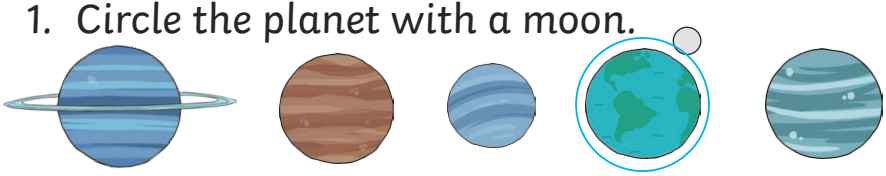

Circle the planet with a moon.

2.

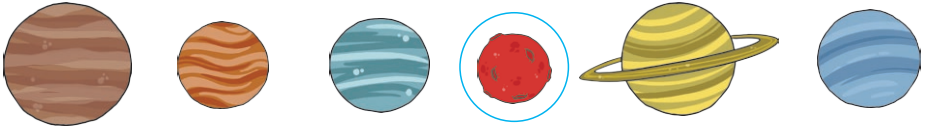

Circle the smallest planet.

3.

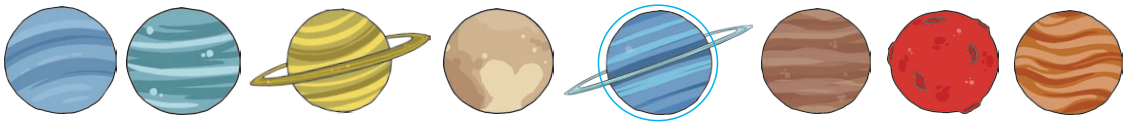

Circle the fourth planet from the right.

4.

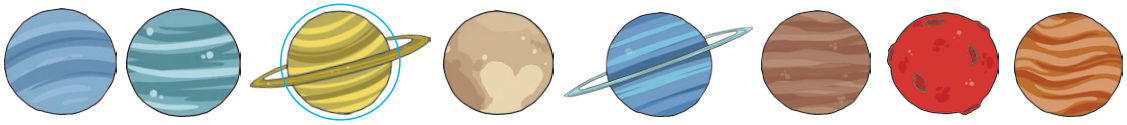

Circle the third planet from the left.

5.

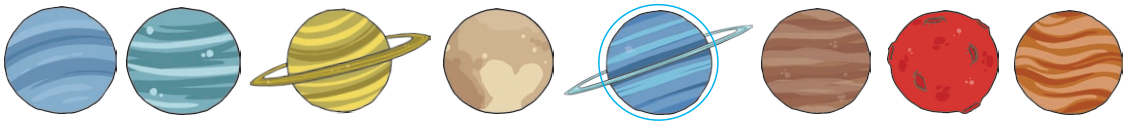

Circle the fifth planet from the left.

6.

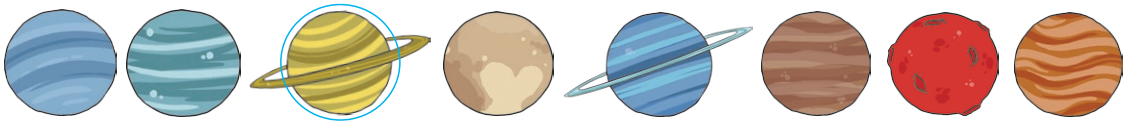

Circle the sixth planet from the right.

7.

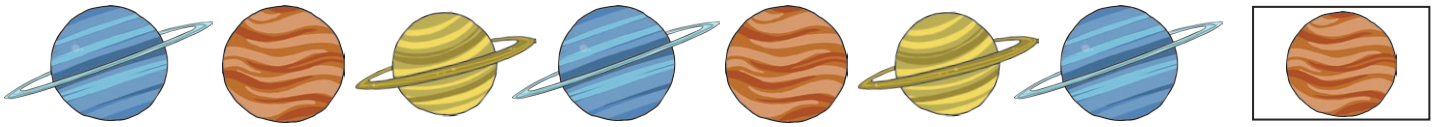

What planet comes next in this sequence? Draw the planet that is missing.

8.

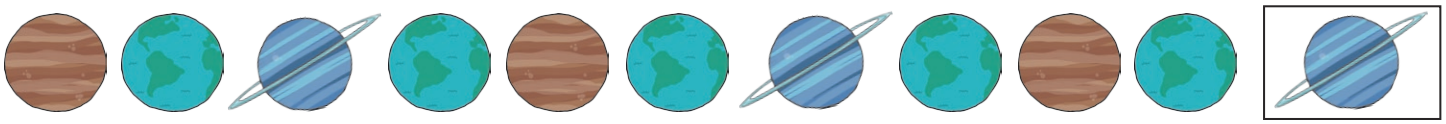

What planet comes next in this sequence? Draw the planet that is missing.

9.

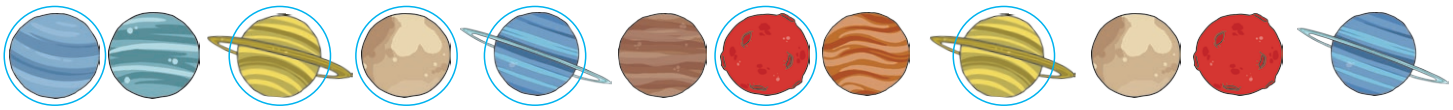

Circle half of the planets. (Accept any six planets.)

10. Create your own problem using the planets. (Answers will vary.)