Date:

To explore the value of musical notes

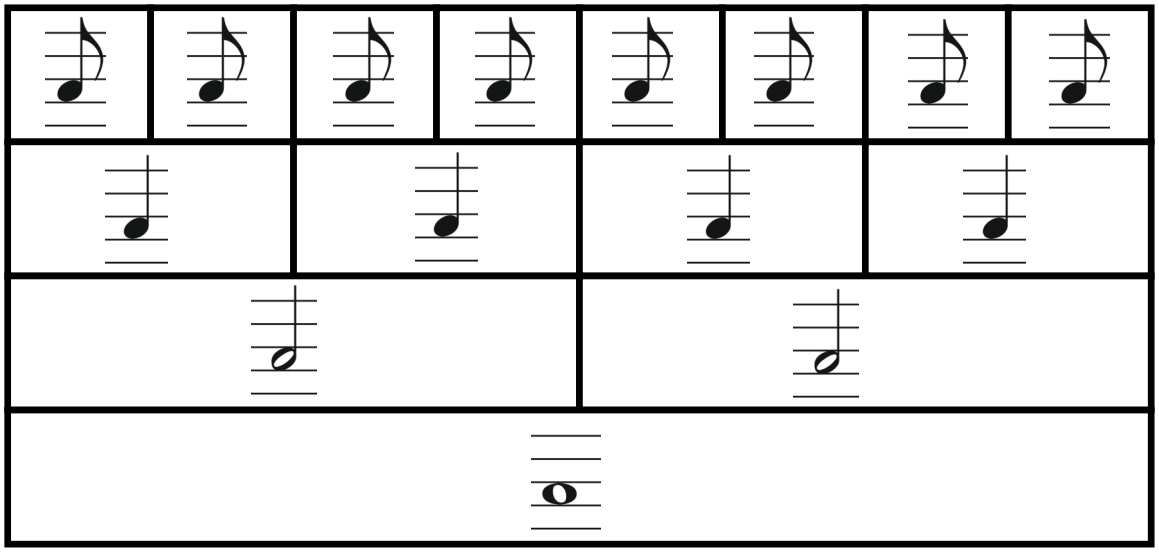

What is the fractional value of these notes?

	Name	Fractional value
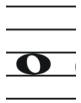		
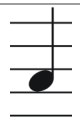		
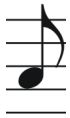		

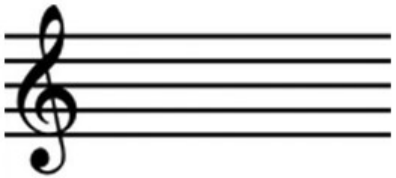

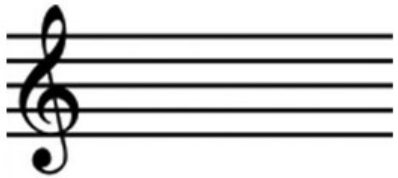

Find two different ways to show three quarters (3/4)

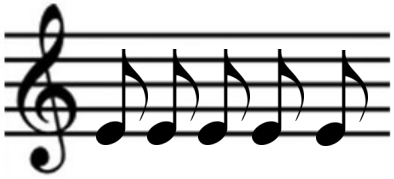

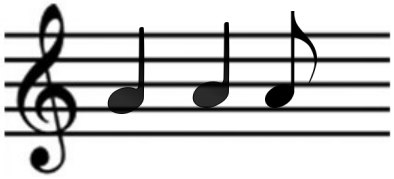

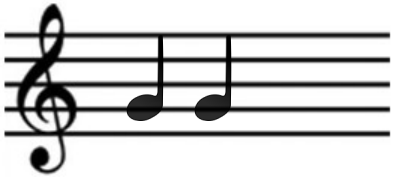

What is the fraction shown in each image?